Name: _____ Period: _____ Date: _____

Quadratic Graphs and Their Properties Bell Work

Graph each quadratic function given below.

1)

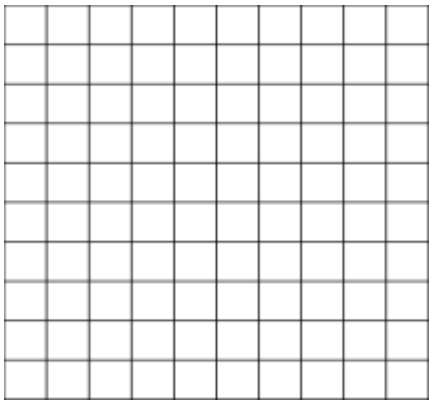

$y = 4x^2$

2)

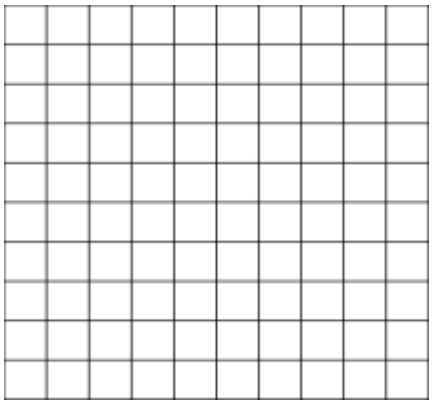

$y = -1.5x^2$

3)

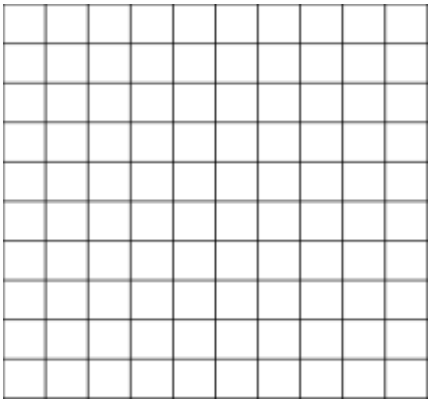

$y = x^2 - 3$

4)

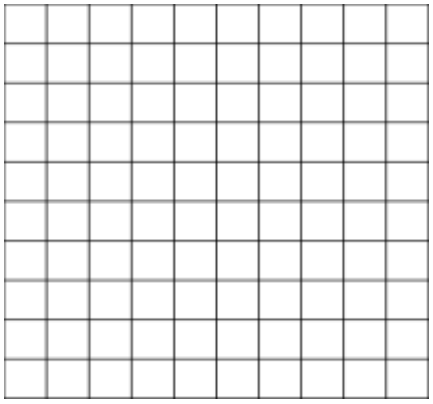

$y = -2x^2 + 1$

Copyright © Algebra1Coach.com

Algebra1Coach.com

Name: _____ Period: _____ Date: _____

Quadratic Graphs and Their Properties Bell Work

Answer Key

Graph each quadratic function given below.

1)

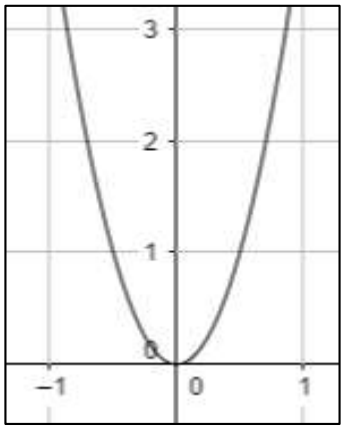

$y = 4x^2$

2)

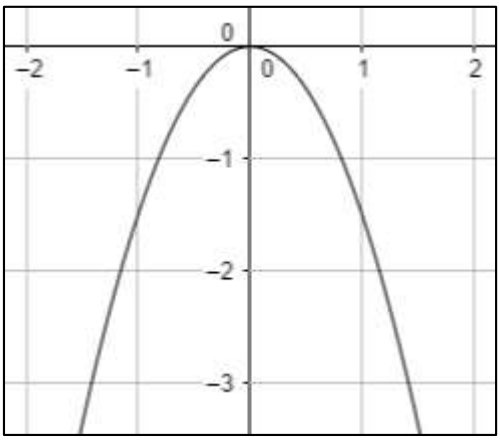

$y = -1.5x^2$

3)

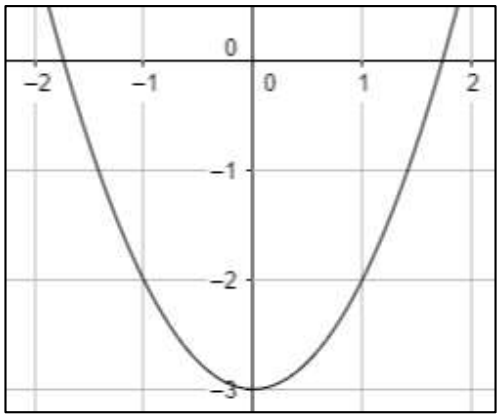

$y = x^2 - 3$

4)

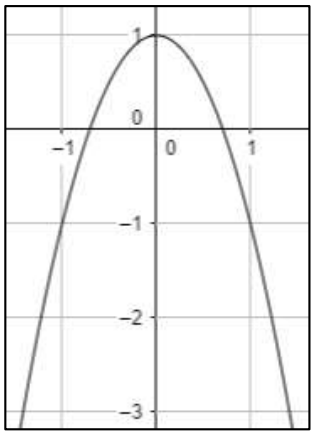

$y = -2x^2 + 1$

Copyright © Algebra1Coach.com

Algebra1Coach.com